Adı : .....
Soyadı: .....

1 . Sınıf
Matematik

Toplama İşlemi
Alıştırmalar-2

Toplayıp sonucunu yazınız.

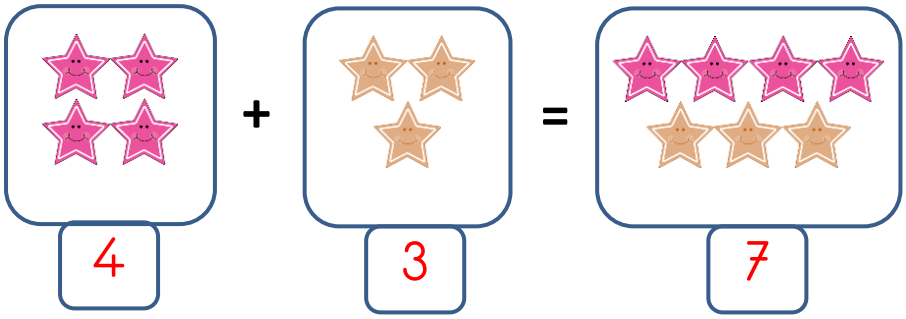

4 + 3 = 7

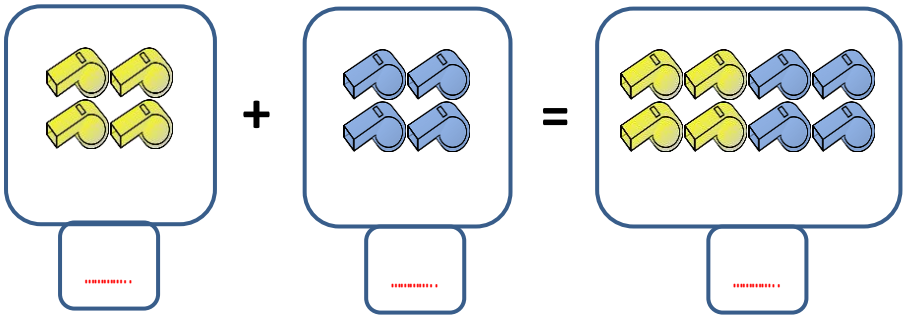

..... + ... = ...

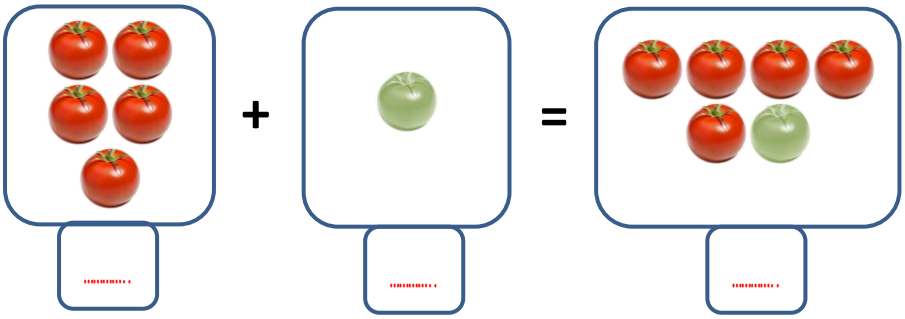

..... + ... = ...

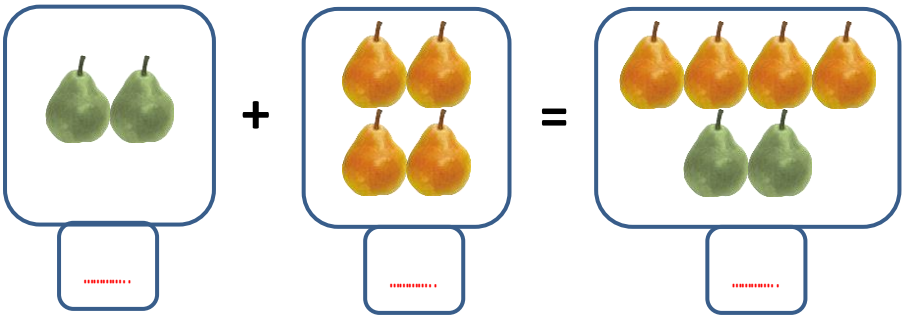

..... + ... = ...

Adı : .....
Soyadı: .....

1 . Sınıf
Matematik

Toplama İşlemi
Alıştırmalar-2

Toplayıp sonucunu yazınız.

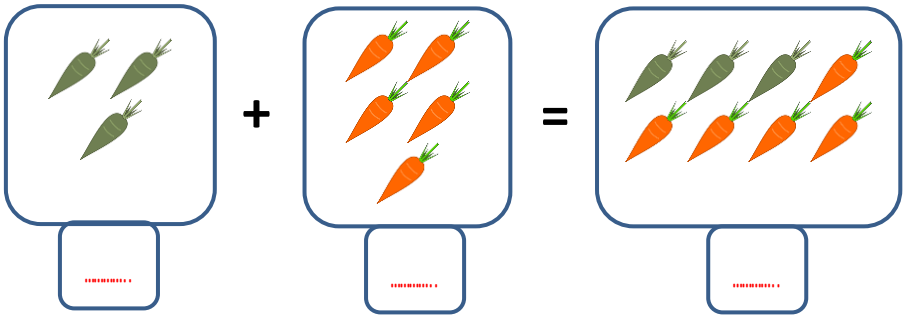

..... + ... = ...

..... + ... = ...

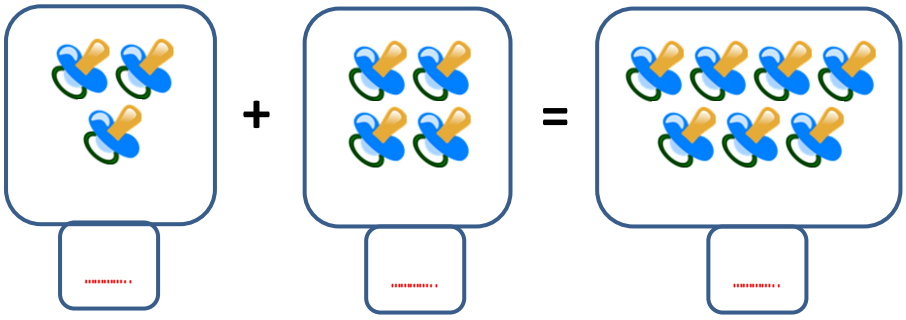

..... + ... = ...

..... + ... = ...

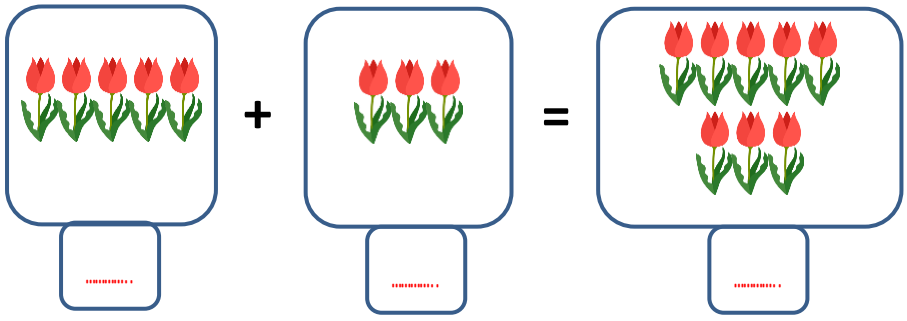

..... + ... = ...

..... + ... = ...

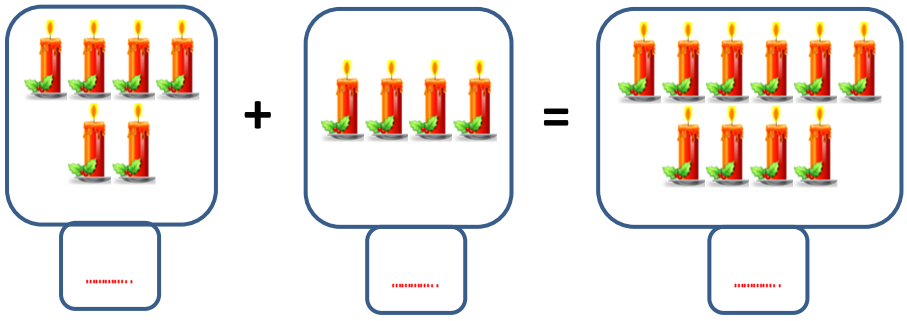

..... + ... = ...

Mustafa Kabul